Ime i Prezime : _____

Datum : _____

matematika.
otroci.org

GEOMETRIJA

1.

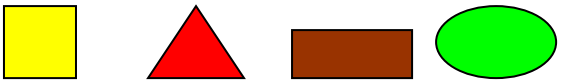

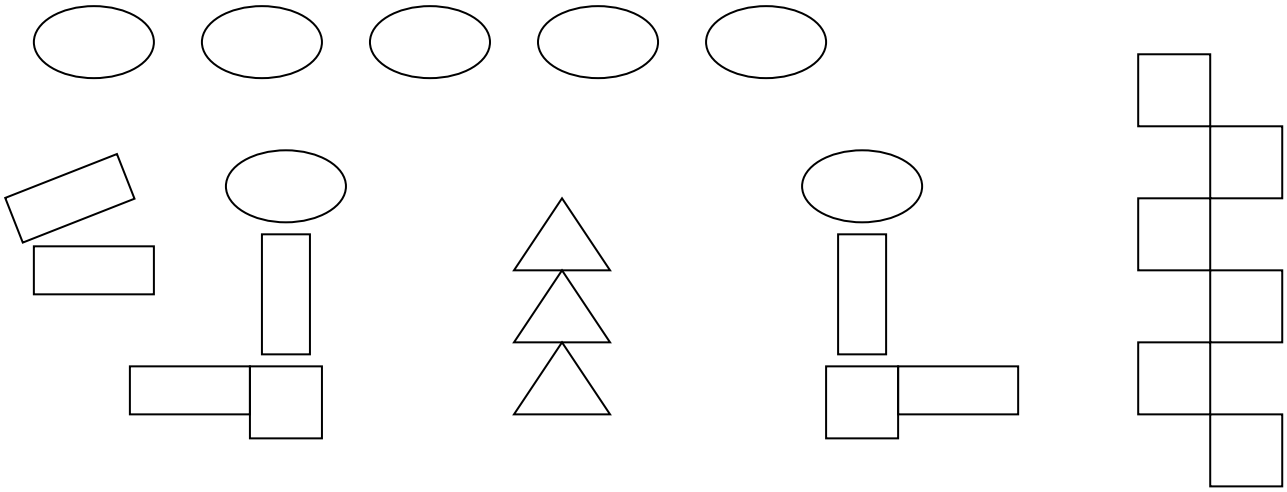

Oboji:

2. Prikaži broj likova iz gornjeg zadatka u tablici.

3. Nacrtaj 5 prekidanih zatvorenih crta i 5 prekidanih otvorenih crta.

Svih 230 radnih listova iz predmeta matematika za 3. razred, zajedno s rješenjima, dostupno vam je u našoj trgovini.
Za narudžbu posjetite https://trgovina-matematika.otroci.org/.
© matematika.otroci.org – Sva prava pridržana. Proizvod je autorsko djelo i zaštićen je zakonom o autorskim pravima.
Autor Nataša Anderlić. Upotreba na vlastitu odgovornost.